Drawing the Time to 5 Minutes

Help Hannah the Horse draw the minute hand and hour hand on each clock to show the time given. The first one has been done for you.

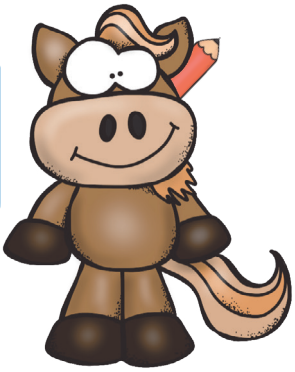

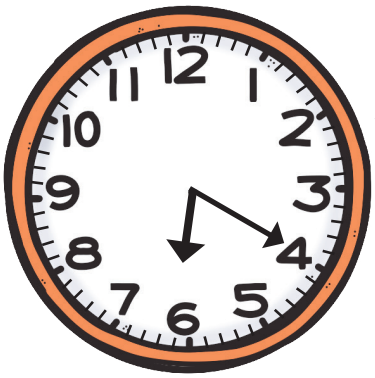

20 minutes past 6

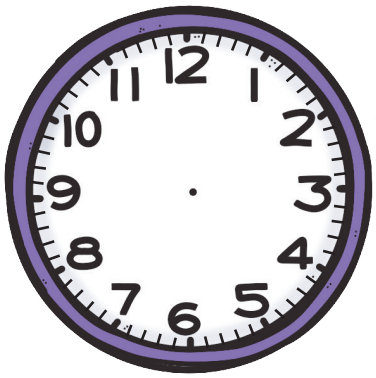

10 minutes to 9

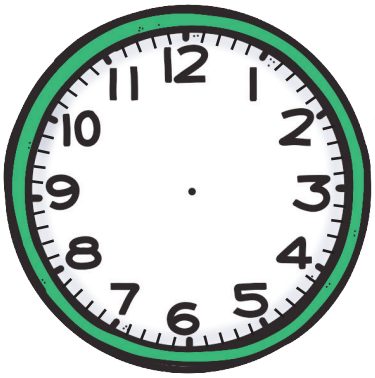

25 minutes to 11

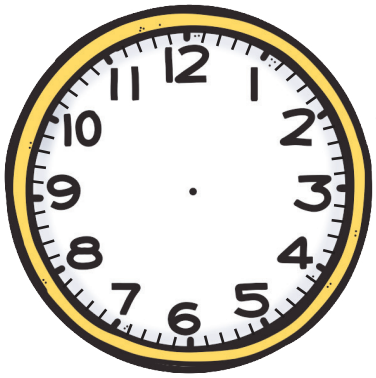

5 minutes past 3

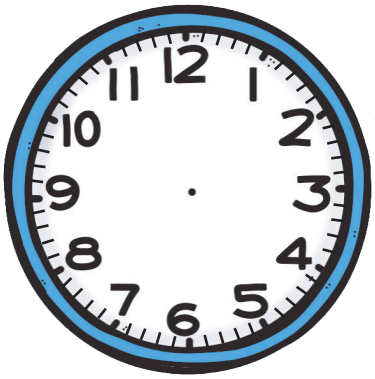

5 minutes to 8

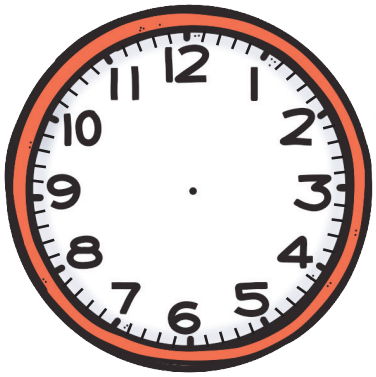

10 minutes past 1

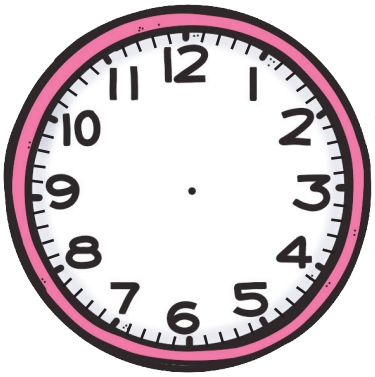

20 minutes to 4

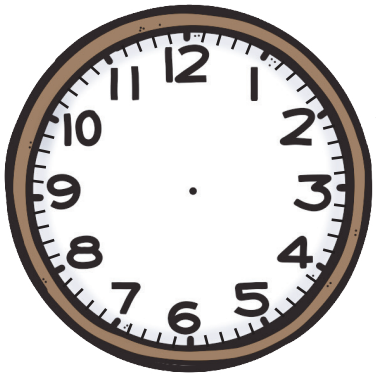

25 minutes past 5

Drawing the Time to 5 Minutes

Answers

Help Hannah the Horse draw the minute hand and hour hand on each clock to show the time given. The first one has been done for you.

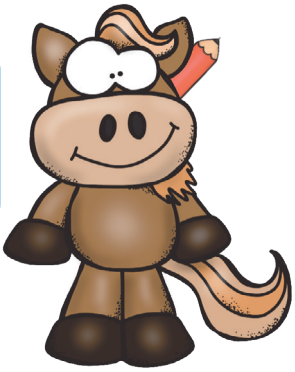

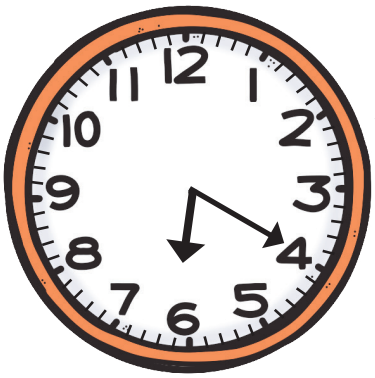

20 minutes past 6

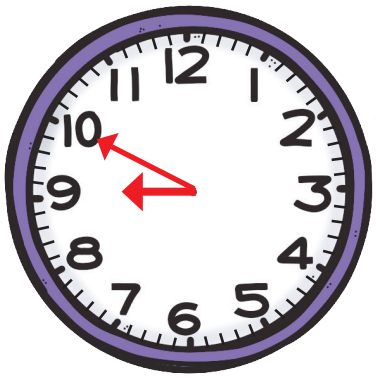

10 minutes to 9

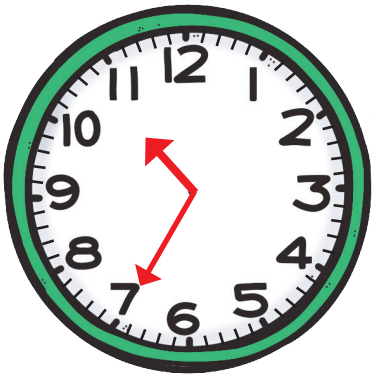

25 minutes to 11

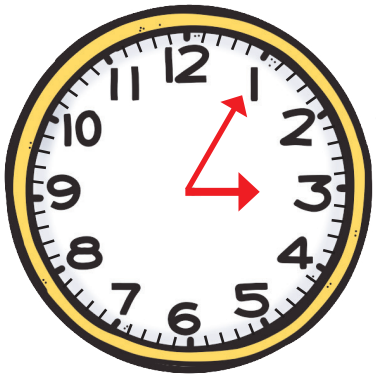

5 minutes past 3

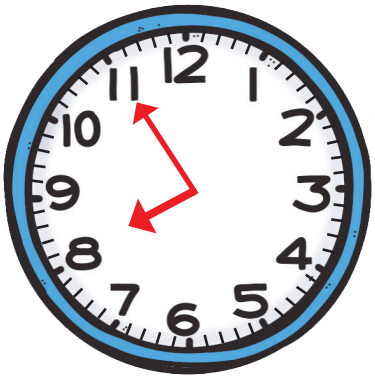

5 minutes to 8

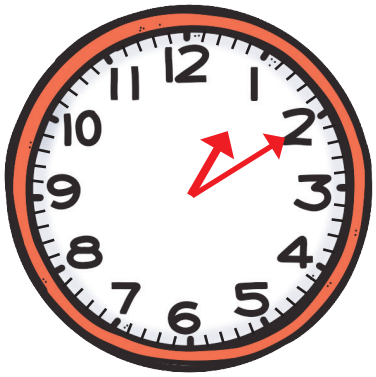

10 minutes past 1

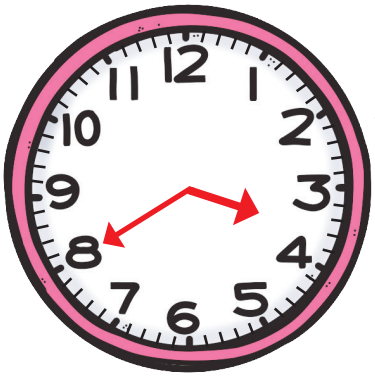

20 minutes to 4

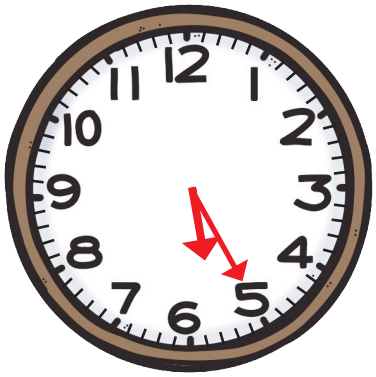

25 minutes past 5